# How many Butterflies?

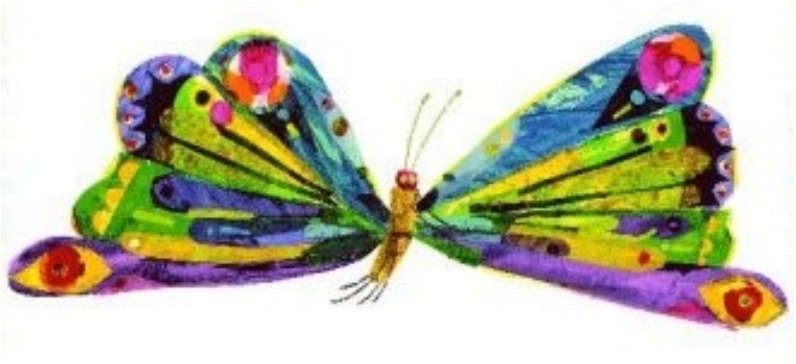

One butterfly.

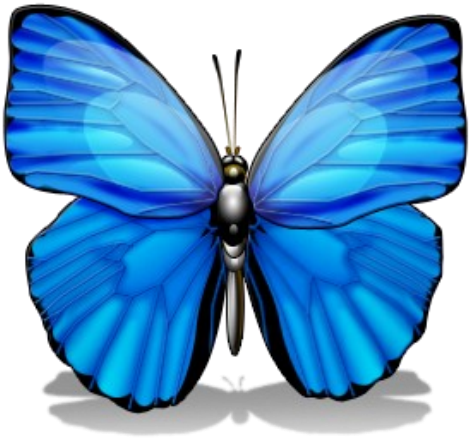

1

1+1+1=1

Provided for home and personal use from www.1plus1plus1equals1.blogspot.com

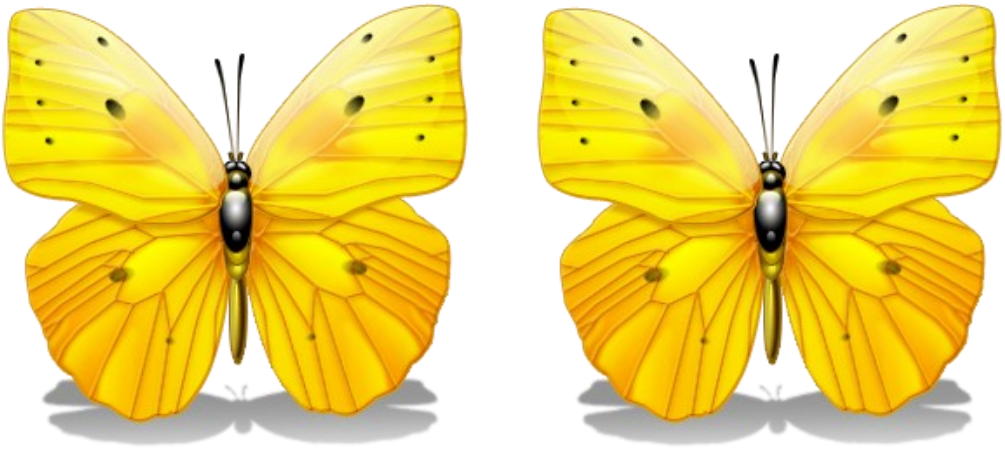

Two butterflies.

2

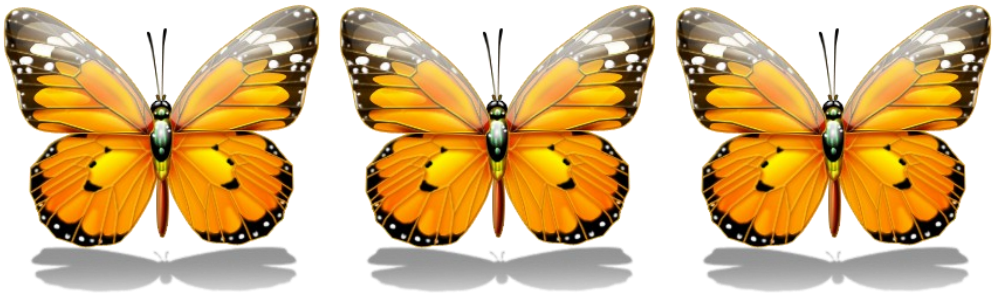

Three butterflies.

3

1+1+1=1

Provided for home and personal use from www.1plus1plus1equals1.blogspot.com

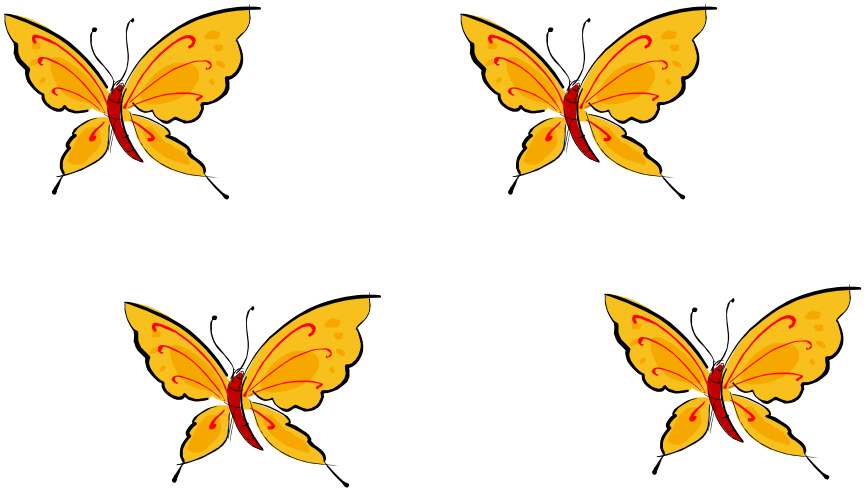

Four butterflies.

4

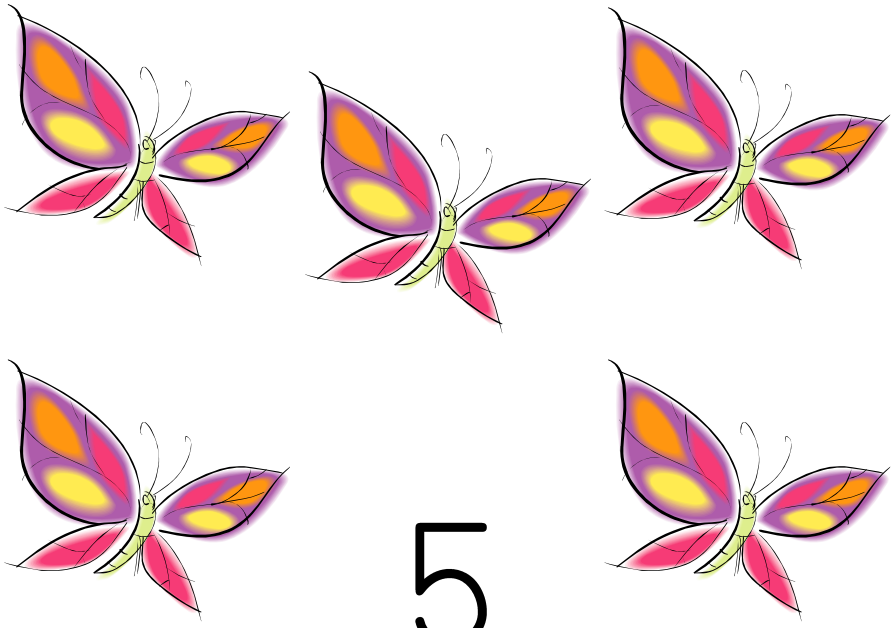

Five butterflies.

5

1+1+1=1

Provided for home and personal use from www.1plus1plus1equals1.blogspot.com

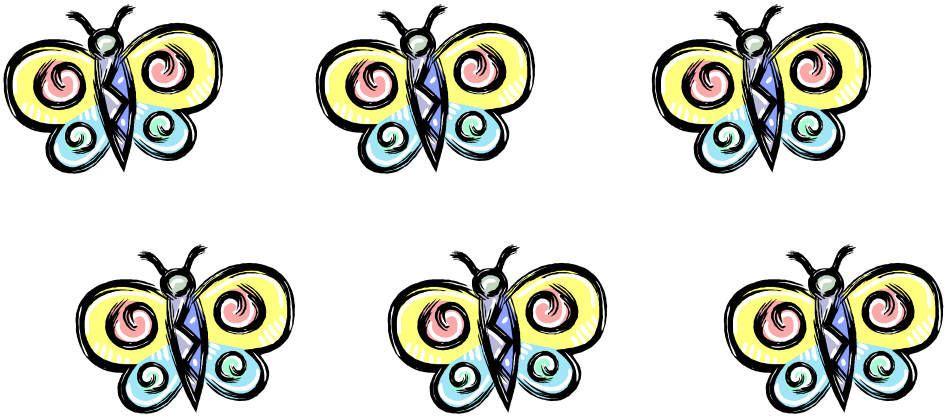

Six butterflies.

6

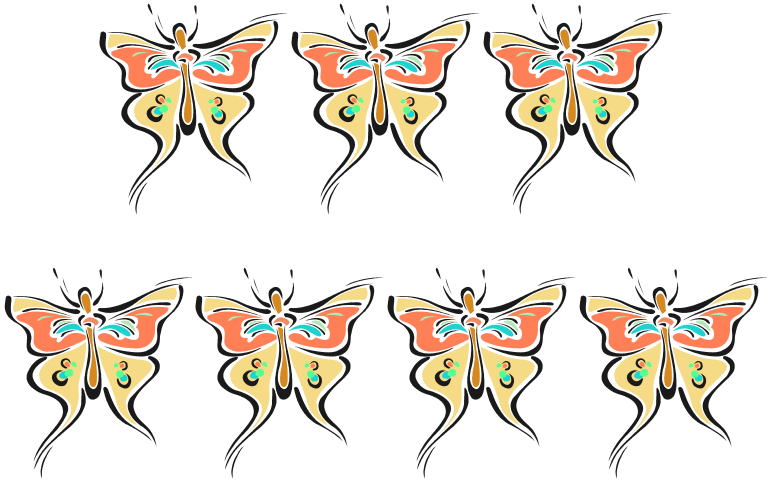

Seven butterflies.

7

1+1+1=1

Provided for home and personal use from www.1plus1plus1equals1.blogspot.com

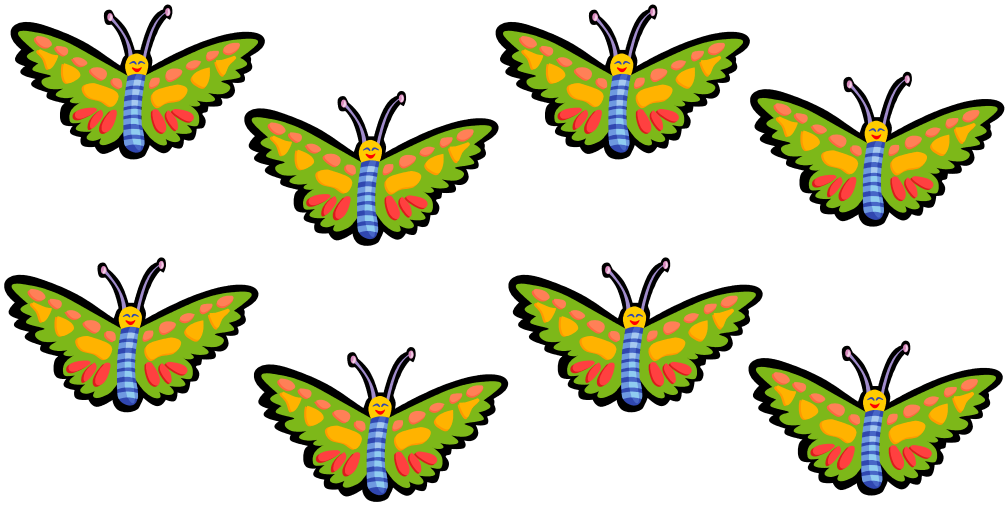

Eight butterflies.

8

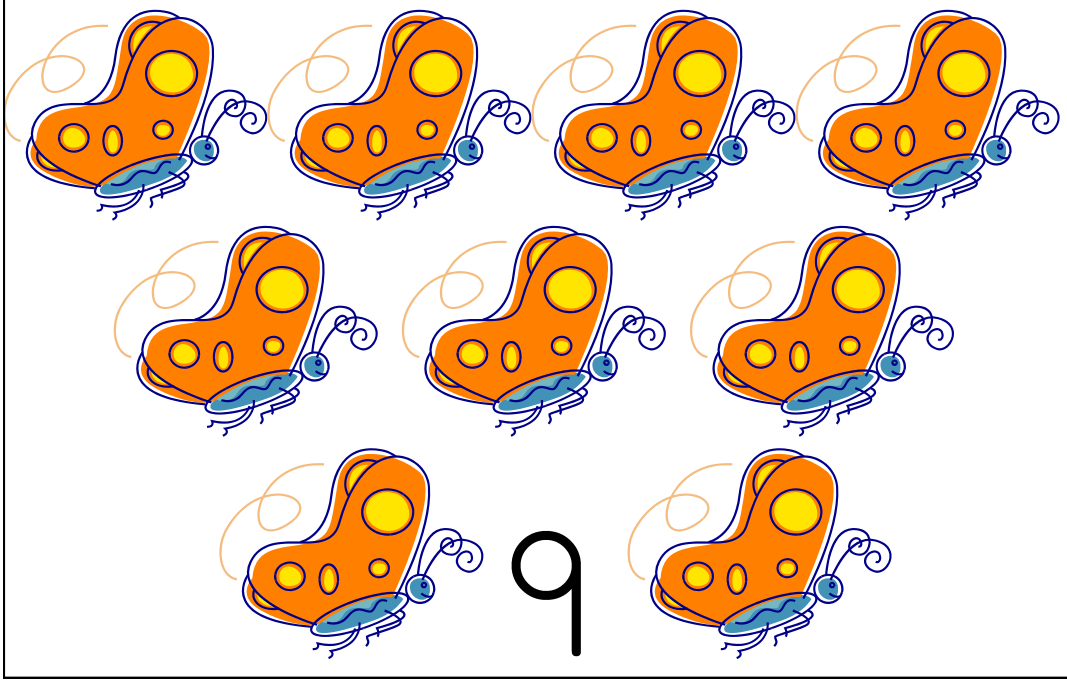

Nine butterflies.

9

1+1+1=1

Provided for home and personal use from www.1plus1plus1equals1.blogspot.com

Ten butterflies.

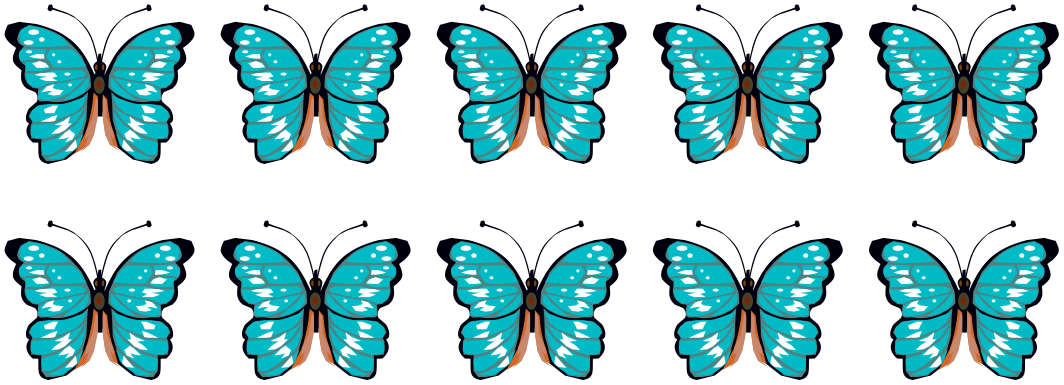

10

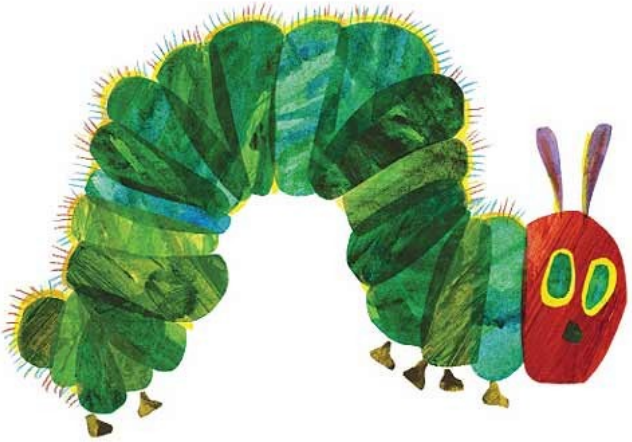

the very hungry caterpillar

1+1+1=1

Provided for home and personal use from www.1plus1plus1equals1.blogspot.com